External assessment 2022

Question and response book

Psychology

Paper 1

Time allowed

- Perusal time — 10 minutes
- Working time — 90 minutes

General instructions

- Answer all questions in this question and response book.
- QCAA-approved calculator permitted.
- Planning paper will not be marked.

Clear zone — margin trimmed off after completion of assessment

Queensland Government | QCAA Queensland Curriculum & Assessment Authority

Section 1 (20 marks)

- 20 multiple choice questions

Section 2 (35 marks)

- 13 short response questions

LUI

School code

School name

Given name/s

Family name

Book of books used

Attach your barcode ID label here

Section 1

Instructions

- Choose the best answer for Questions 1–20.
- This section has 20 questions and is worth 20 marks.
- Use a 2B pencil to fill in the A, B, C or D answer bubble completely.
- If you change your mind or make a mistake, use an eraser to remove your response and fill in the new answer bubble completely.

	A	B	C	D
Example:	●	○	○	○

	A	B	C	D
1.	○	○	○	○
2.	○	○	○	○
3.	○	○	○	○
4.	○	○	○	○
5.	○	○	○	○
6.	○	○	○	○
7.	○	○	○	○
8.	○	○	○	○
9.	○	○	○	○
10.	○	○	○	○

	A	B	C	D
11.	○	○	○	○
12.	○	○	○	○
13.	○	○	○	○
14.	○	○	○	○
15.	○	○	○	○
16.	○	○	○	○
17.	○	○	○	○
18.	○	○	○	○
19.	○	○	○	○
20.	○	○	○	○

Do not write outside this box.

Section 2

Instructions

- Write using black or blue pen.
- If you need more space for a response, use the additional pages at the back of this book.
  - On the additional pages, write the question number you are responding to.
  - Cancel any incorrect response by ruling a single diagonal line through your work.
  - Write the page number of your alternative/additional response, i.e. See page …
  - If you do not do this, your original response will be marked.
- This section has 13 questions and is worth 35 marks.

Question 21 (2 marks)

Identify the two main structures of the central nervous system.

1. _____

2. _____

Do not write outside this box.

Question 22 (3 marks)

Explain how advertising, video games and social media can influence aggression.

Do not write outside this box.

Question 23 (2 marks)

Identify two roles of Geschwind's territory in language processing.

Do not write outside this box.

Question 24 (1 mark)

Following a car accident, a person is uncoordinated and walking unsteadily. Identify the area of the brain that is most likely damaged.

Question 25 (1 mark)

Contrast self-serving bias and confirmation bias.

Do not write outside this box.

Question 26 (2 marks)

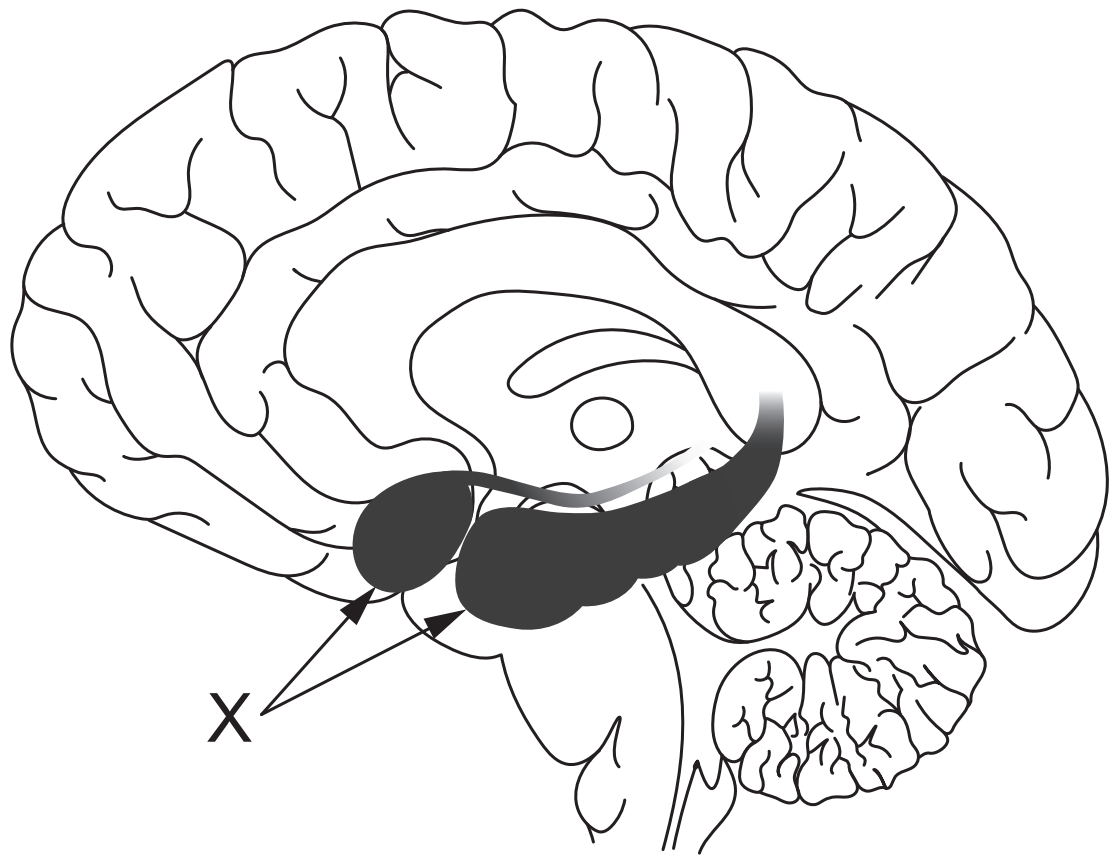

a) Identify the area labelled X. [1 mark]

b) Describe a role of the area identified in Question 26a). [1 mark]

Do not write outside this box.

Question 27 (3 marks)

Describe prejudice and provide two examples.

Do not write outside this box.

Question 28 (2 marks)

Describe altruism and provide an example of this behaviour.

Do not write outside this box.

Question 29 (2 marks)

Describe retrieval failure and identify a strategy that could prevent it.

Do not write outside this box.

Question 30 (2 marks)

Identify one strength and one limitation of social identity theory.

Do not write outside this box.

Question 31 (5 marks)

Miller (1984) asked groups of middle-class adults and children aged 8, 11 and 15 from two different cultures to narrate antisocial behaviours and explain what prompts them. The proportion of dispositional attributions for each culture are shown.

Group	Culture 1	Culture 2
8-year-olds	0.13	0.08
11-year-olds	0.13	0.07
15-year-olds	0.30	0.07
Adults	0.45	0.15

Describe dispositional attributions and identify two observed differences between cultures 1 and 2. Use data to explain your reasoning.

Do not write outside this box.

Do not write outside this box.

Do not write outside this box.

Do not write on this page

This page will not be marked

Continue to the next page

Question 32 (5 marks)

a) Identify the capacity and duration of short-term memory without the use of strategies. [2 marks]

Capacity: _____

_____

_____

Duration: _____

_____

_____

b) Describe chunking and discuss one argument for using chunking and one argument against using it to increase the capacity of short-term memory. [3 marks]

_____

_____

_____

_____

_____

Do not write outside this box.

Do not write outside this box.

Question 33 (5 marks)

Draw and label a diagram to demonstrate neurotransmission.

Note: If you make a mistake in the diagram, draw a single diagonal line through your work and use the additional response space at the back of this question and response book.

End of paper

Do not write outside this box.

Additional page for student responses

Write the question number you are responding to.

Do not write outside this box.

Additional page for student responses

Write the question number you are responding to.

Do not write outside this box.

Additional page for student responses

Write the question number you are responding to.

Do not write outside this box.

Additional page for student responses

Write the question number you are responding to.

Do not write outside this box.

Additional page for student responses

Write the question number you are responding to.

Do not write outside this box.

Additional page for student responses

Write the question number you are responding to.

Do not write outside this box.

Additional page for student responses.

Write the question number you are responding to.

Do not write outside this box.

References

Question 26

Modified from OpenStax College 2013, *The Limbic Lobe*, https://commons.wikimedia.org/wiki/File:1511_The_Limbic_Lobe.jpg. Licensed Creative Commons Attribution 3.0 (CC BY 3.0).

Question 31

Data from Table 2 in Miller, JG 1984, 'Culture and the development of everyday social explanation', *Journal of Personality and Social Psychology*, 46, 961–78, www.researchgate.net/publication/16462204_Culture_and_the_Development_of_Everyday_Social_Explanation

© State of Queensland (QCAA) 2022
Licence: https://creativecommons.org/licenses/by/4.0 | Copyright notice: www.qcaa.qld.edu.au/copyright — lists the full terms and conditions, which specify certain exceptions to the licence. Third-party materials referenced above are excluded from this licence. | Attribution: © State of Queensland (QCAA) 2022

Clear zone — margin trimmed off after completion of assessment